1ねんせい

さくらんぼけいさん ひきざん ステップ３（8）

ねん　　くみ　なまえ

(1) 11-4=

(2) 15-9=

(3) 13-8=

(4) 12-6=

(5) 14-8=

(6) 11-5=

(7) 16-8=

(8) 13-4=

(9) 12-7=

(10) 15-6=

(11) 13-8=

(12) 17-9=

(13) 14-5=

(14) 12-4=

(15) 11-8=

(16) 16-7=

幼児・小学生・中学生向けの無料学習プリントサイト 学習プリント.com

このプリントはウェブサイトで無料ダウンロードできます　http:// 学習プリント .com